Phase Changes

In the table below, insert the appropriate Phase Change for each Change of State. Indicate whether the change is *Endothermic or Exothermic* and provide an example of each.

State of Matter	Phase Change	State of Matter	Endothermic/ Exothermic?	Example
Solid		Liquid		
Liquid		Solid		
Gas		Liquid		
Liquid		Gas		
Liquid		Gas		
Solid		Gas		